Name _____ Class _____ Date _____

✓ **Test Review Part "A"**

Find the area of each figure. Round your answers to the nearest tenth.

1.

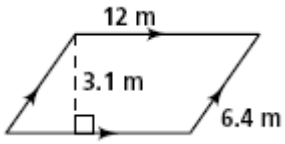

2.

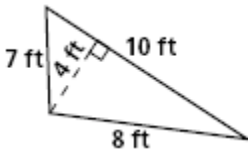

3.

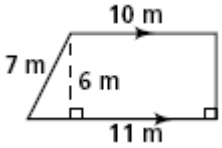

4.

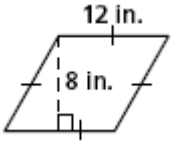

5.

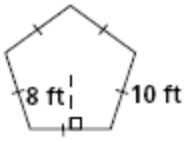

6.

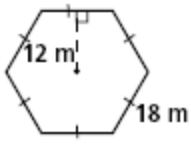

Find the area of each polygon. Round the areas to the nearest tenth.

1. regular octagon
apothem = 6 ft

2. regular decagon
radius = 10 m

3. regular pentagon
apothem = 12 in.

Find the measure of *x* to the nearest tenth.

4.

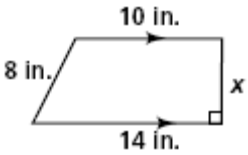

5.

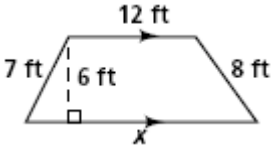

Find the area of each triangle. Round your answers to the nearest tenth.

9.

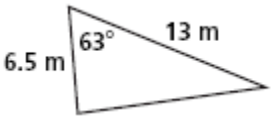

10.

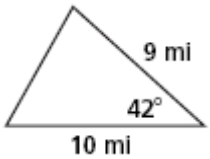

11.

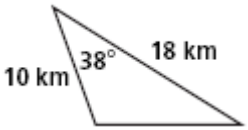